Finding Half and Quarter

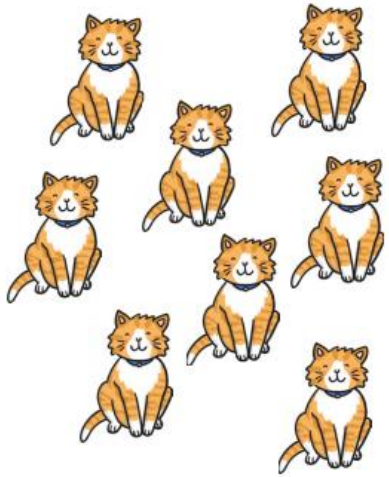

Circle $\frac{1}{4}$ of the cats

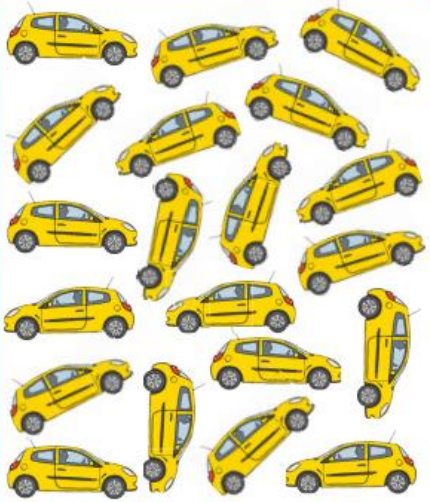

Circle $\frac{1}{4}$ of the cars

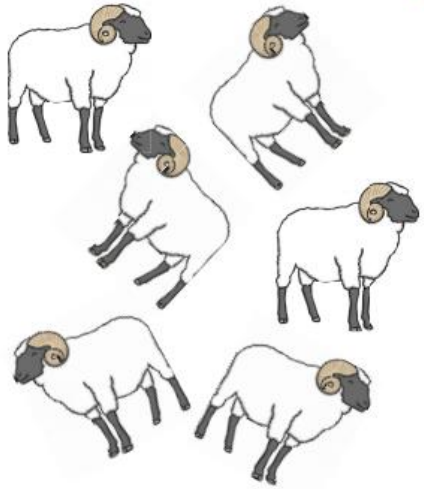

Circle $\frac{1}{2}$ of the sheep

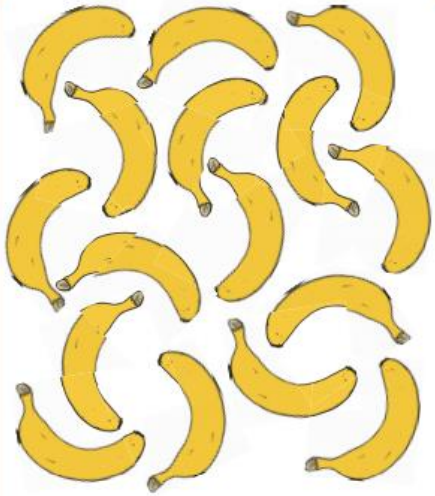

Circle $\frac{1}{4}$ of the bananas

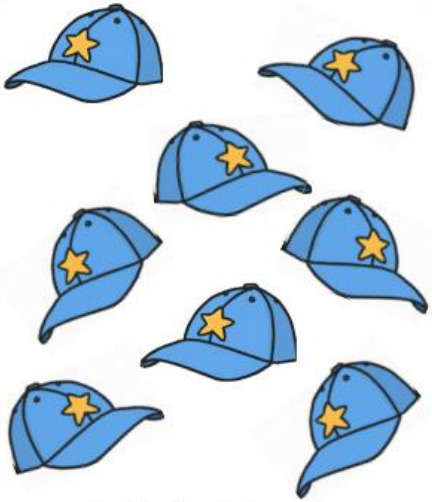

Circle $\frac{1}{4}$ of the caps

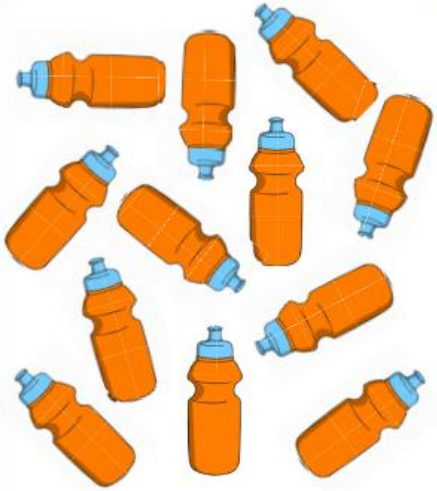

Circle $\frac{1}{2}$ of the bottles

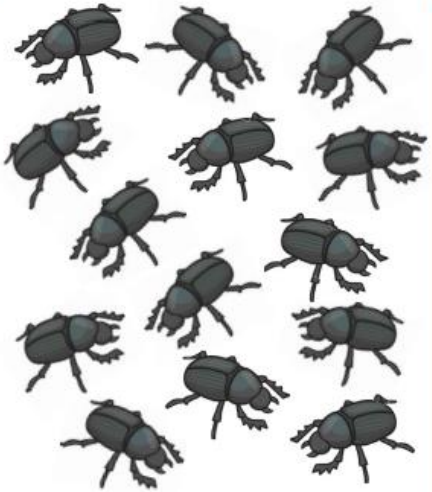

Circle $\frac{1}{2}$ of the beetles

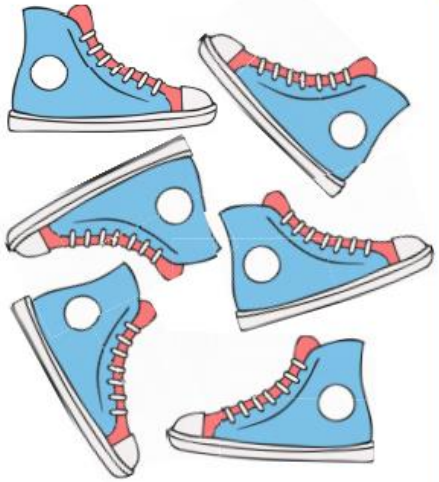

Circle $\frac{1}{2}$ of the shoes